What's the Volume?

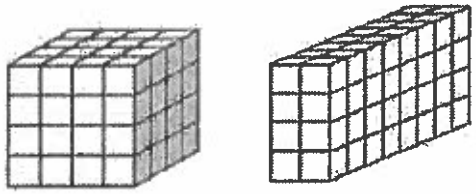

Materials: Volume cards

1. Select four different volume cards.

2. Calculate and record the volume of each figure.

3. Order the cards from least to greatest volume.

4. Complete the following sentences about the cards you selected:

   The total volume of the four figures is .....
   The difference in volume between Card ___ and Card ___ is .....
   Rectangular prisms with an equal volume to Card ___ may have the following dimensions .....

©K-5MathTeachingResources.com

Volume Cards

A

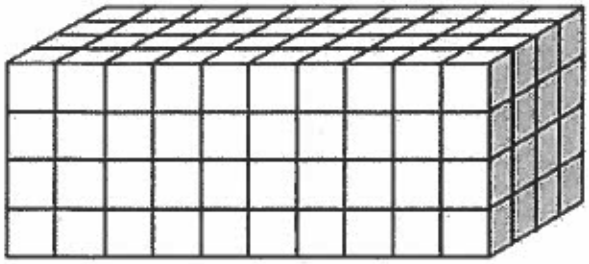

B

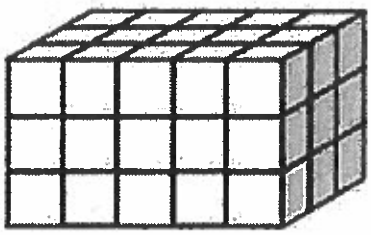

C

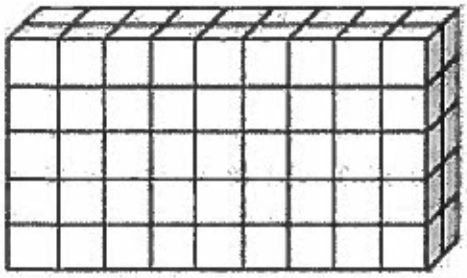

D

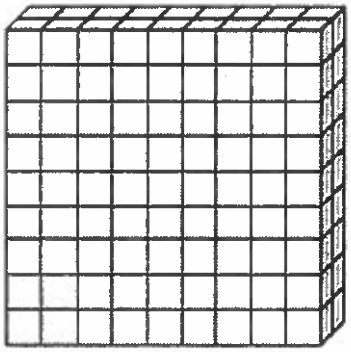

E

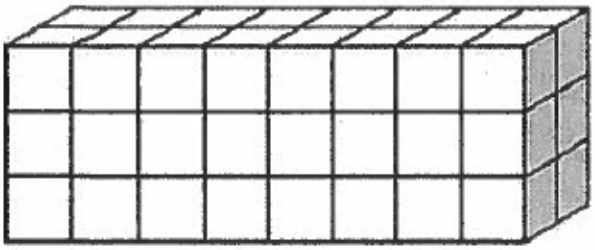

F

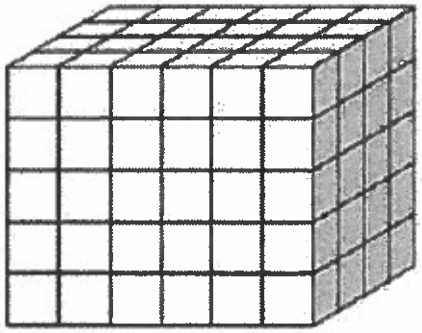

©K-5MathTeachingResources.com